Butterflies and Bees

Name_____

Garden Bug Addition

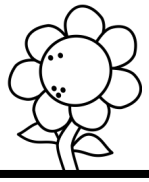

Count. Write the number.

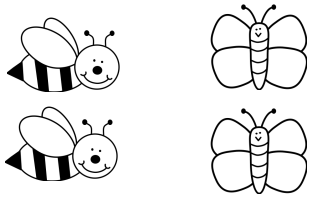

2 + 2 = ☐

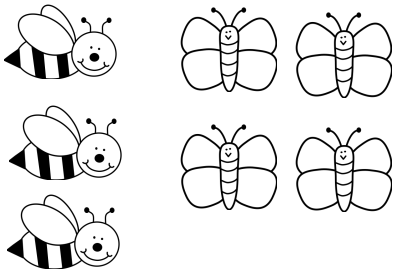

3 + 4 = ☐

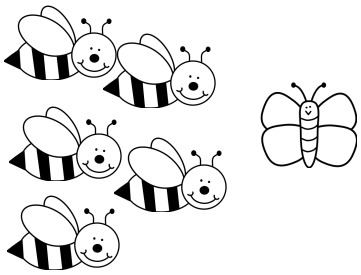

5 + 1 = ☐

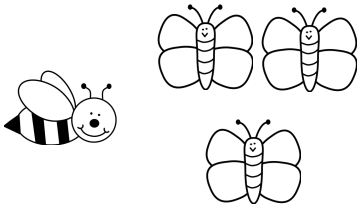

1 + 3 = ☐

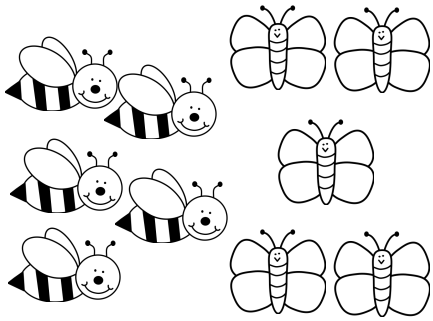

5 + 5 = ☐

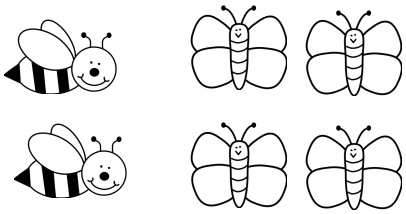

2 + 4 = ☐

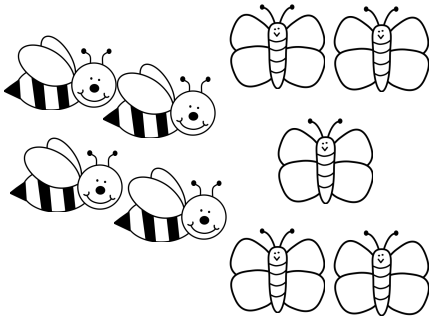

4 + 5 = ☐

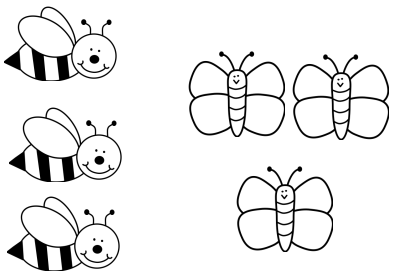

3 + 3 = ☐

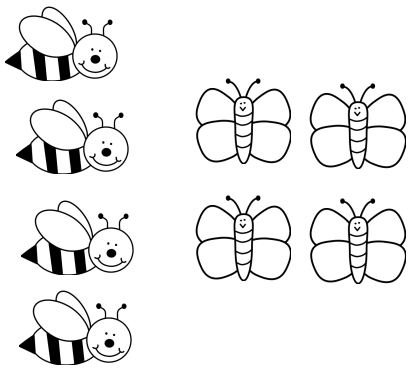

4 + 4 = ☐

Copyright © Free4classrooms.com