Name:_____

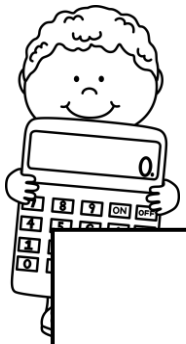

The Math Club

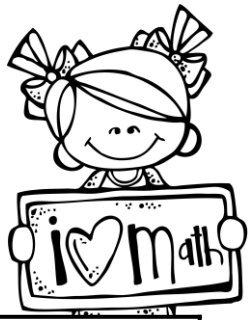

Direction: Use the bar graph below to answer the questions.

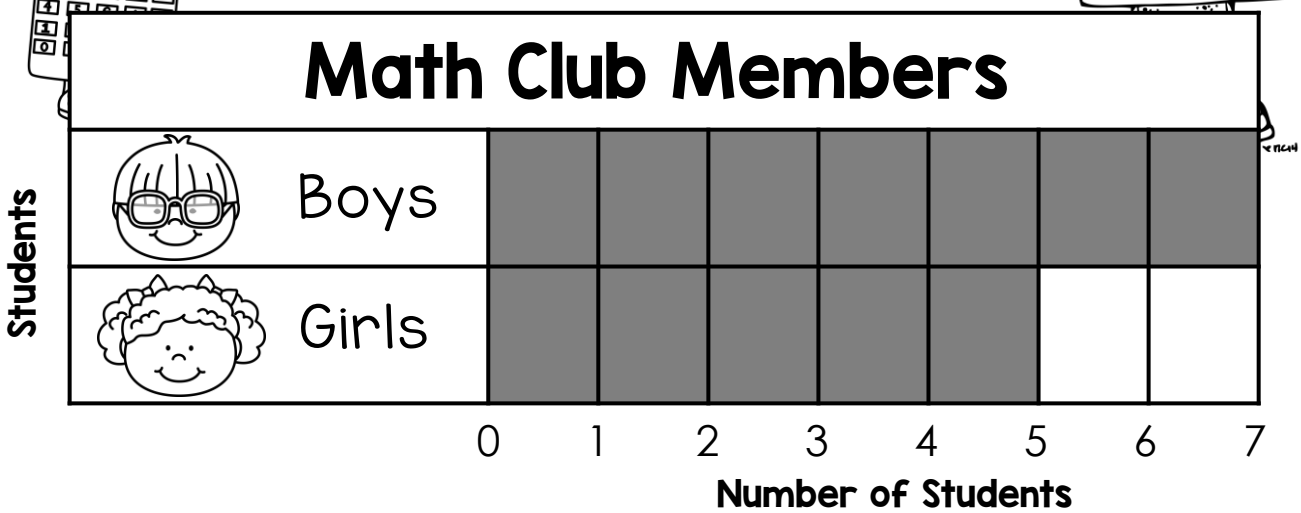

1. How many 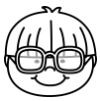 are members of the math club?

_____

2. How many 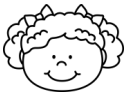 are members of the math club?

_____

3. How many math club members are there in all?

_____

4. How many more 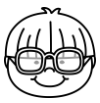 are there than 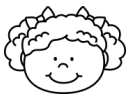 ?

_____

5. Are there fewer 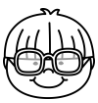 or 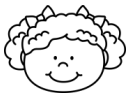 ? _____

© 2015 Created by Mike & Kathy Estela www.chilimath.com