Name_____ Date _____

# How many Pennies?

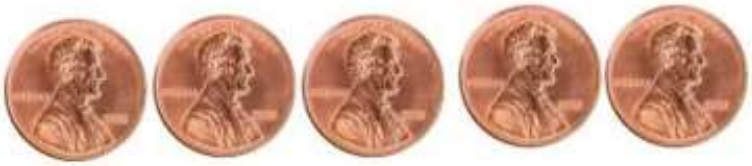

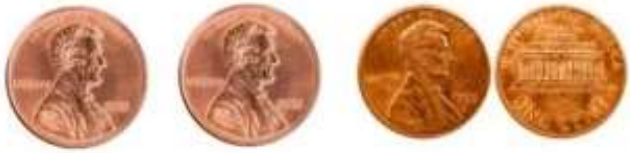

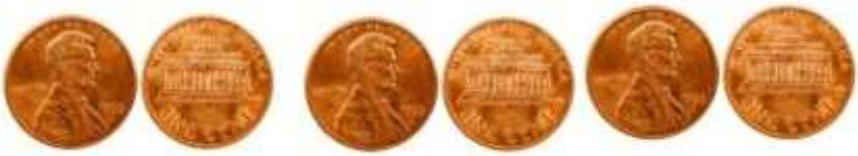

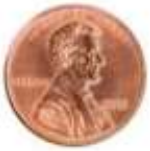

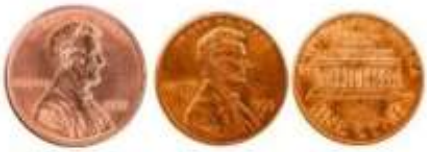

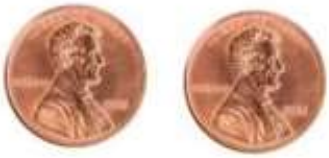

Count the pennies and write the amount in the box